Number Shape Addition to 10

Use the number shapes to work out the answers to each addition question.

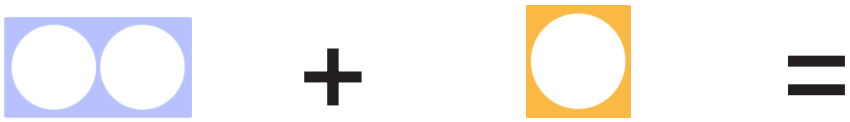

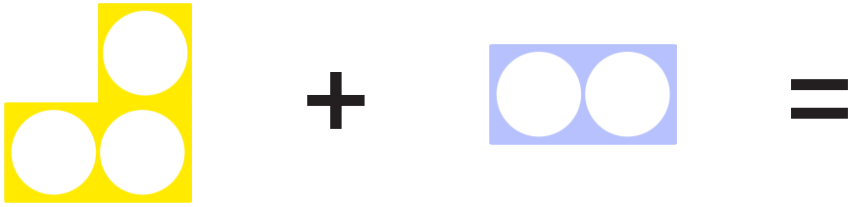

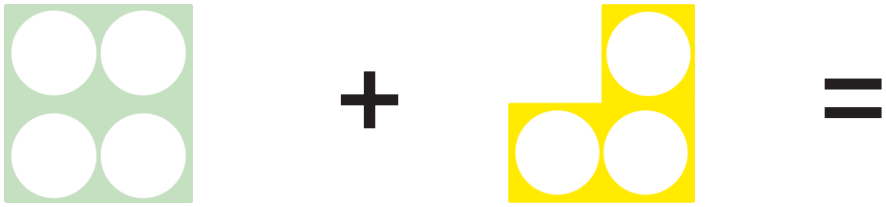

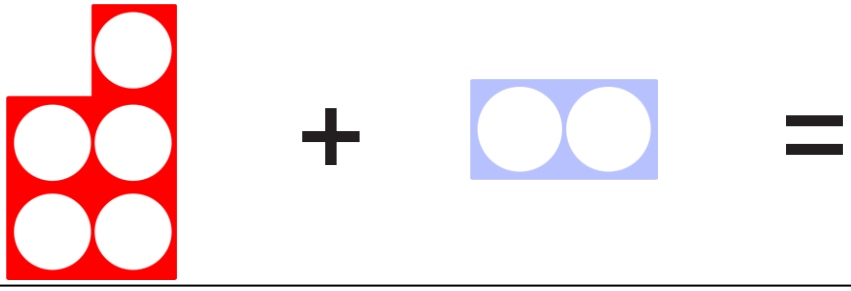

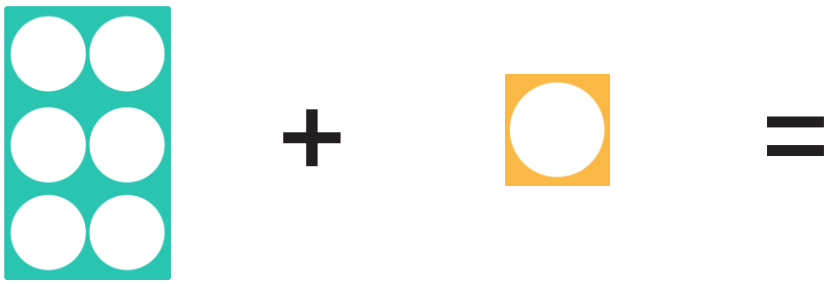

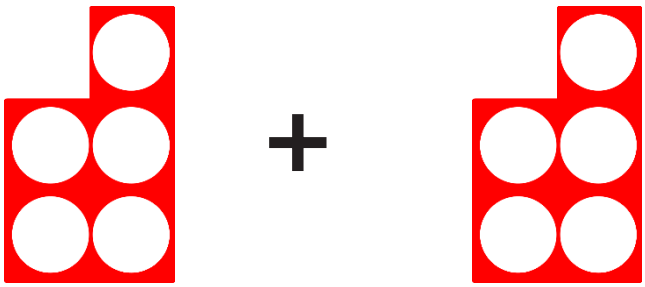

+ =

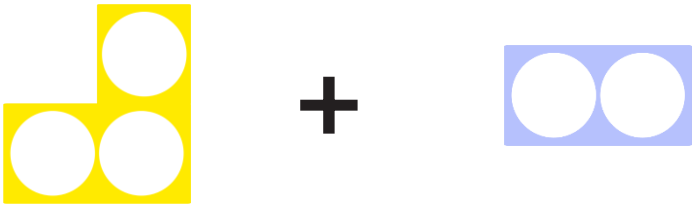

+ =

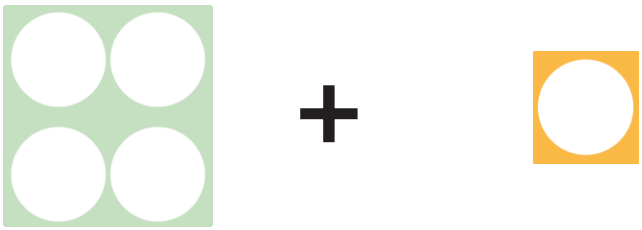

+ =

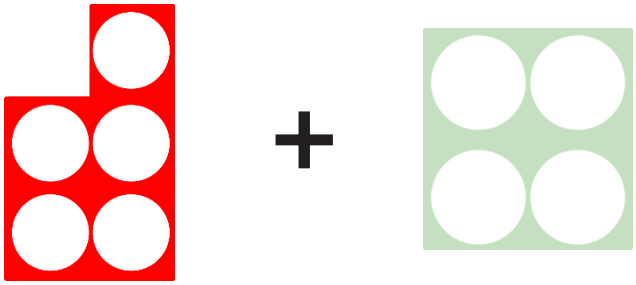

+ =

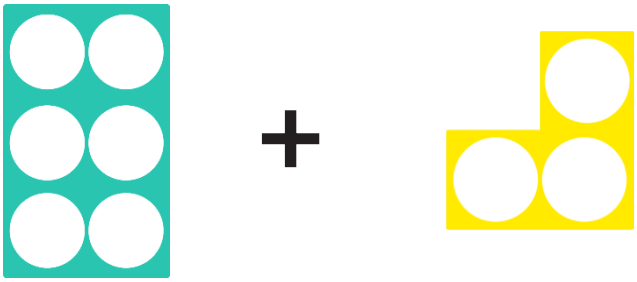

+ =

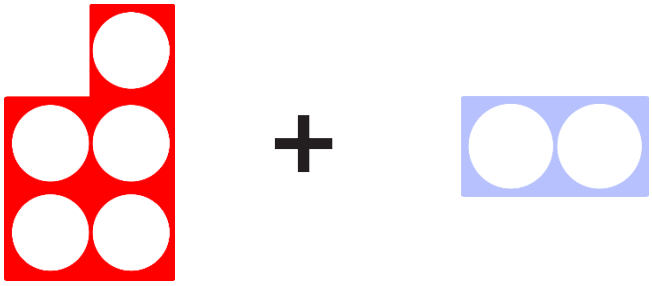

+ =

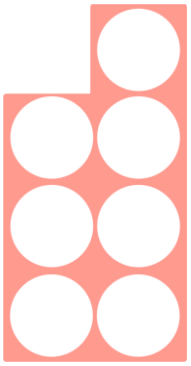

+

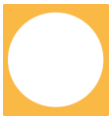

=

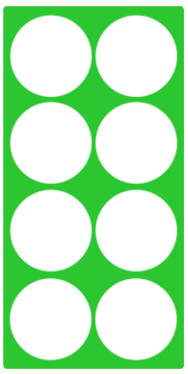

+

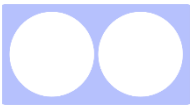

=

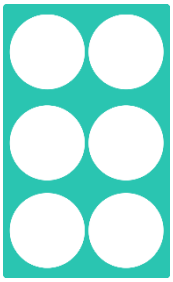

+

=

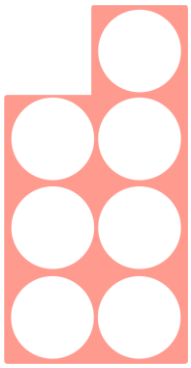

+

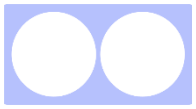

=

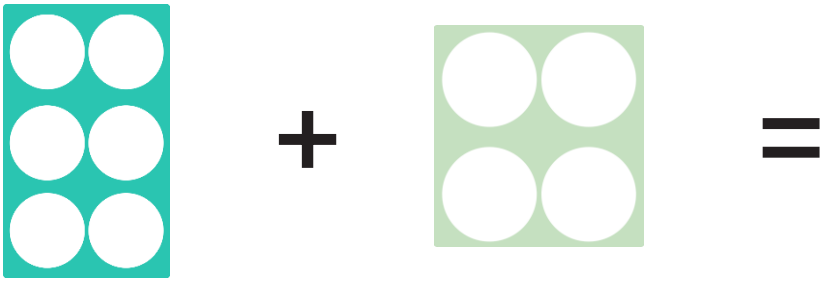

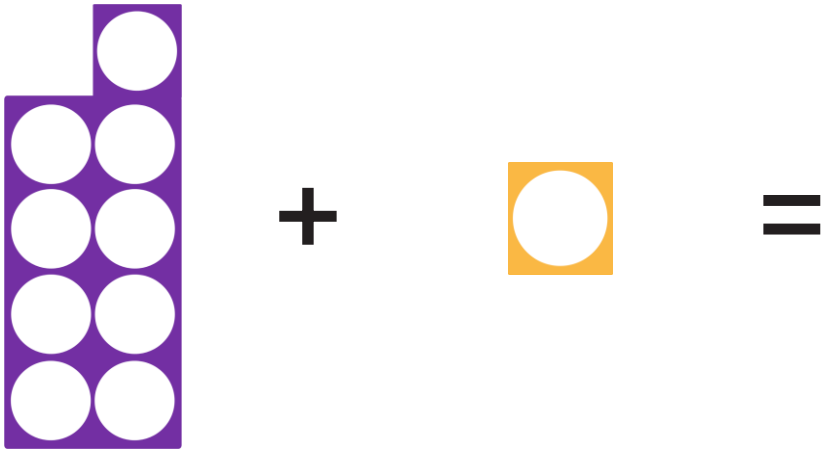

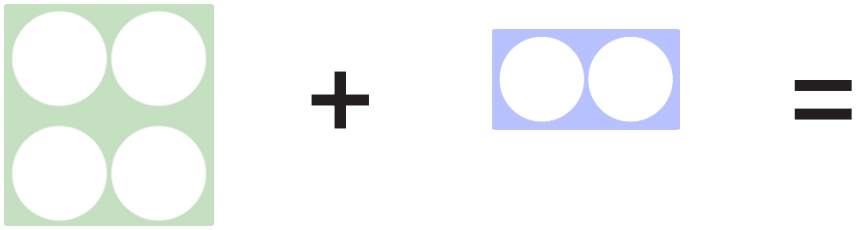